Przeczytaj.

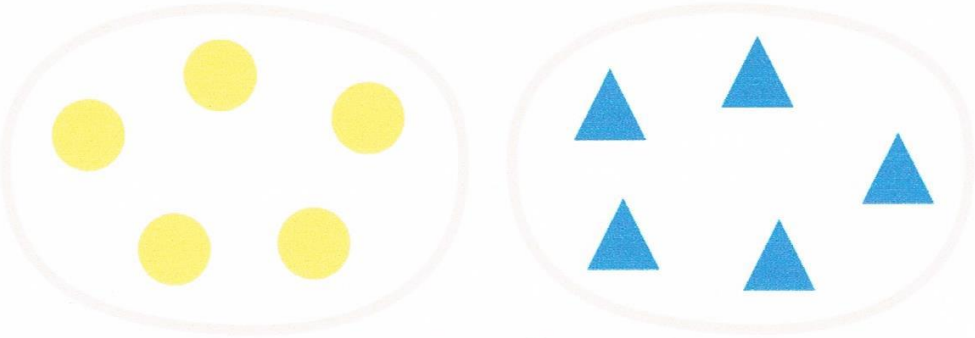

$5 = 5$

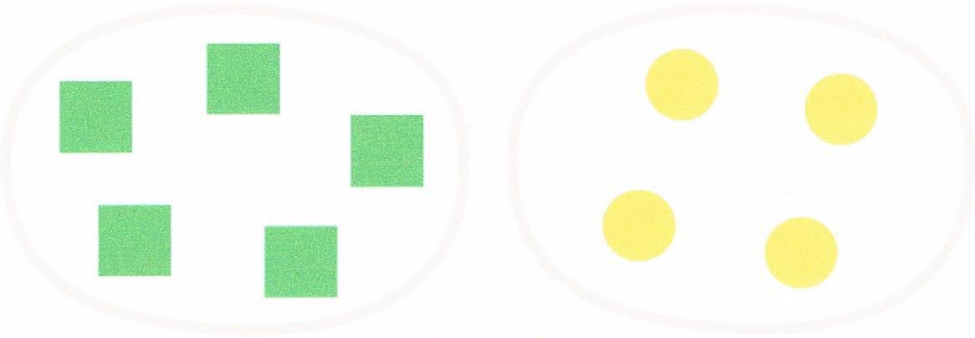

$5 > 4$

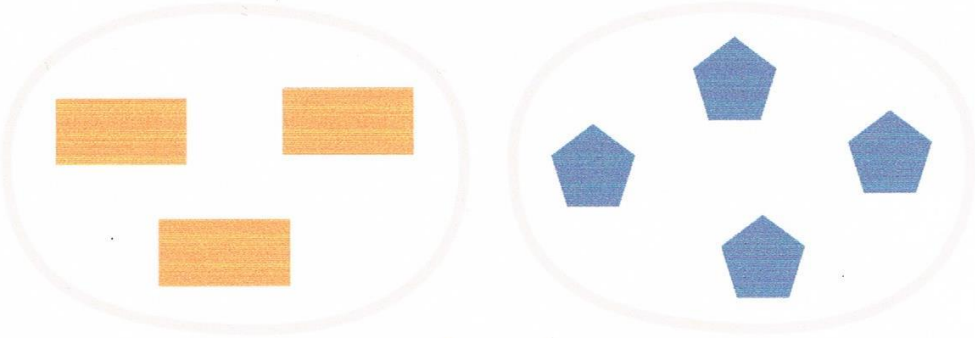

$3 < 4$

Policz takie same figury po lewej stronie karty i po prawej stronie karty. Porównaj ich liczbę. Wpisz odpowiednie liczby i znaki.

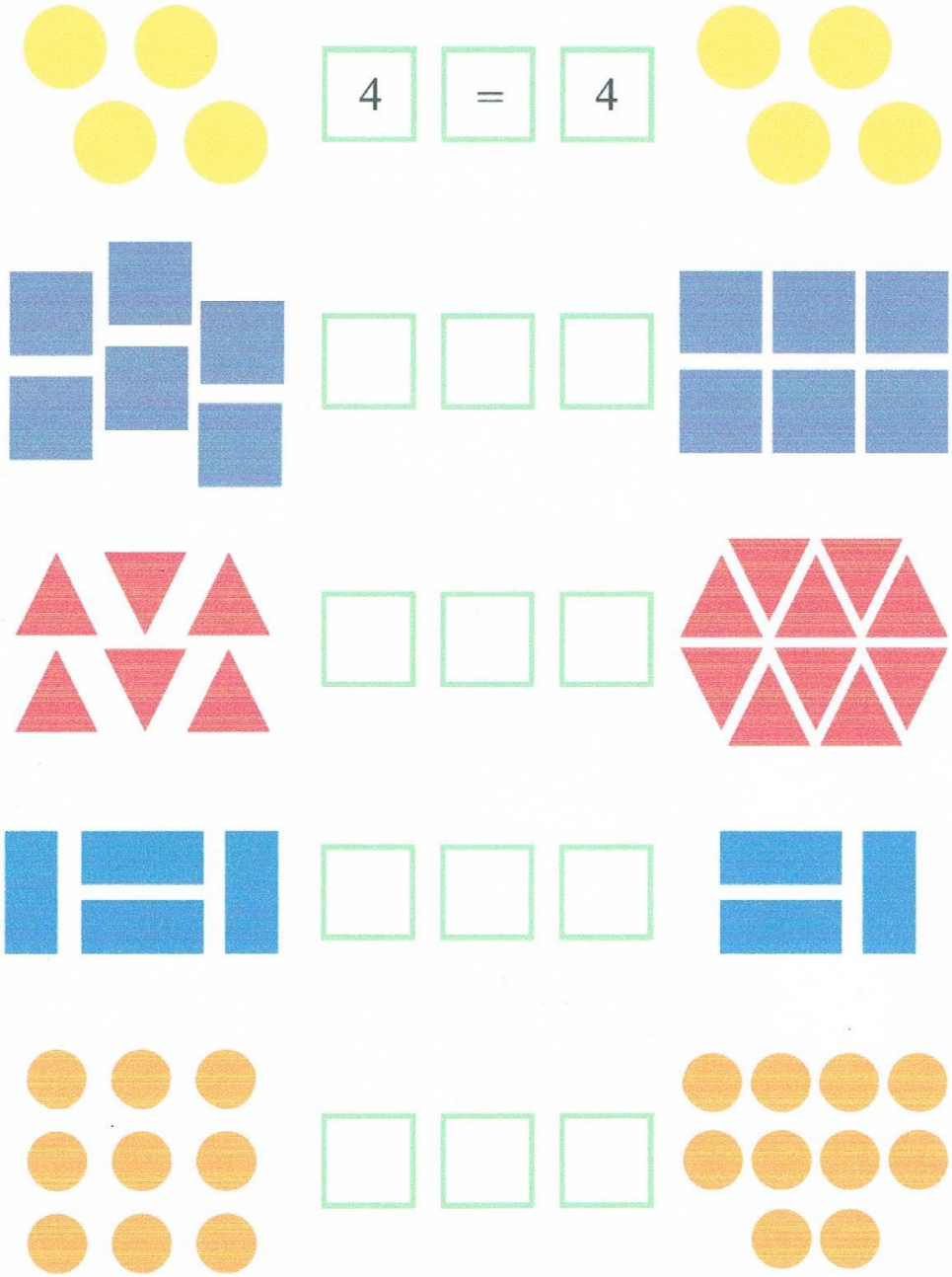

Dorysuj odpowiednią liczbę kwadratów. Wpisz odpowiednie znaki. Przeczytaj.

2	=	2	3	>	2
■ ■		■ ■			
4		3	4		5
5		4	3		3

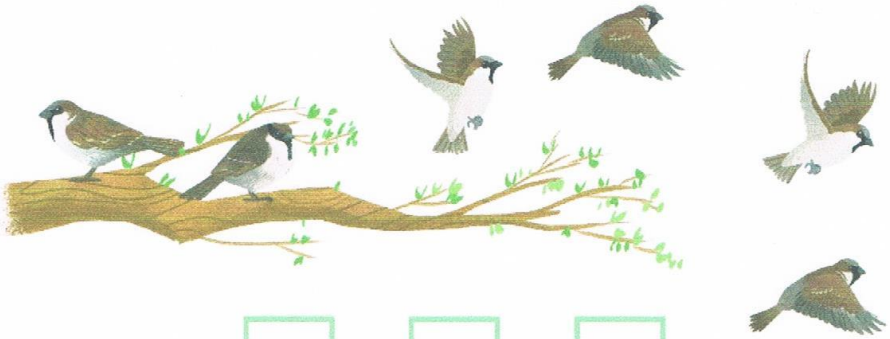

Obejrzyj obrazki. Ułoż do nich zadania. Wpisz odpowiednie liczby.

6 – 4 = ☐

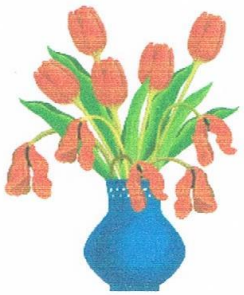

10 – ☐ = ☐

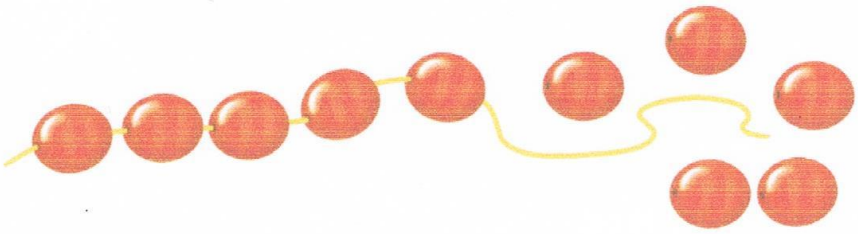

☐ – ☐ = ☐